CONVERSION EXERCISES

Instructions: Show your work to convert each of the following shapes to the correct dimensions in the unit of measurement listed. For example, a 2 inch square would convert to 12p0 X 12p0. For inches, only determine the size to the second decimal place, and do not round up the values. Width values go first in the conversions.

a.

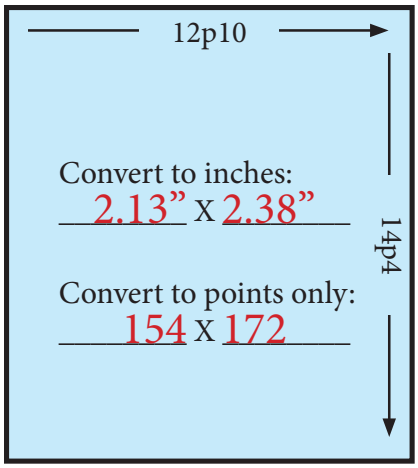

Convert to inches:
2.13” x 2.38”

Convert to points only:
154 x 172

b.

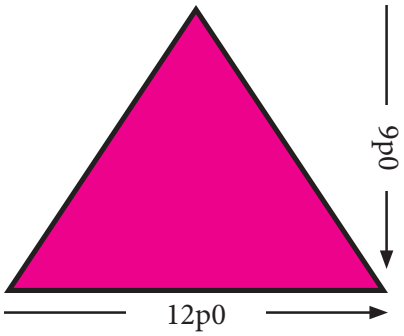

Convert to inches:
2” x 1.5”

Convert to points only:
144 x 108

c.

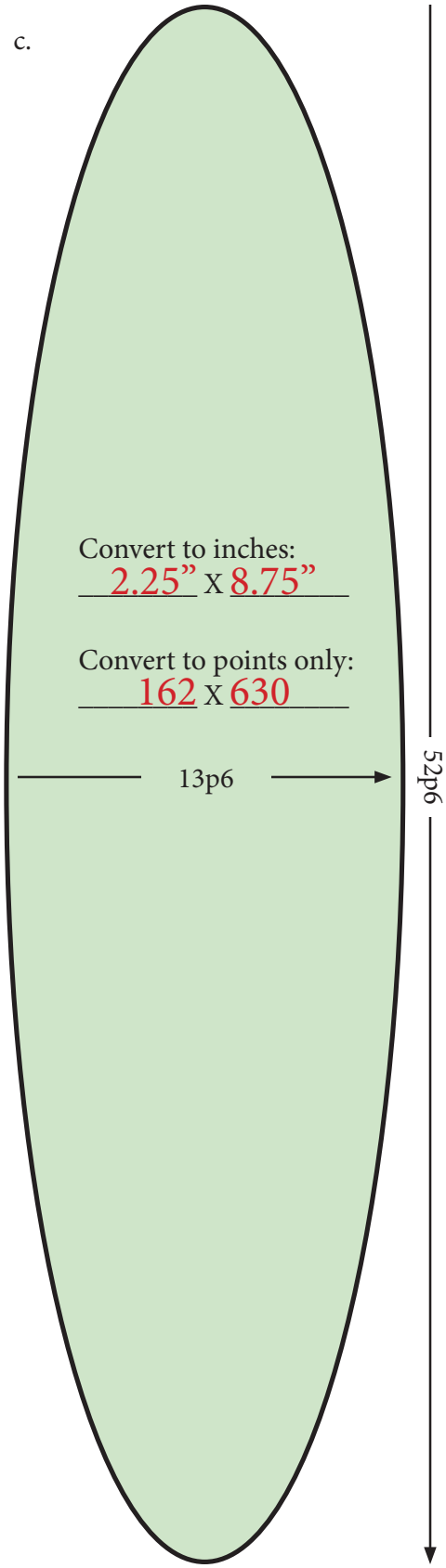

Convert to inches:
2.25” x 8.75”

Convert to points only:
162 x 630

d.

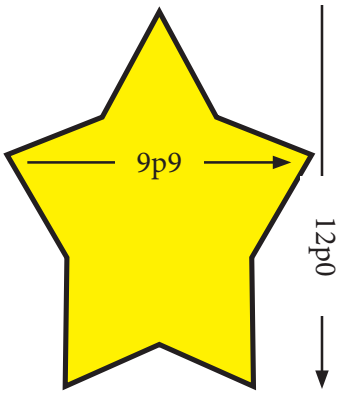

Convert to inches:
1.62” x 2”

Convert to points only:
117 x 144

e.

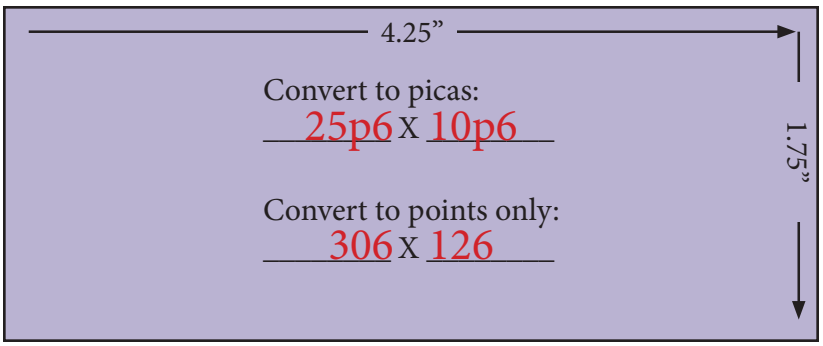

Convert to picas:
25p6 x 10p6

Convert to points only:
306 x 126